Name ..... ID ..... Section ..... Seat No .....

Sirindhorn International Institute of Technology
Thammasat University

Final Exam: Semester 2, 2012

Course Title: CSS322 Security and Cryptography

Instructor: Steven Gordon

Date/Time: Friday 1 March 2013; 13:30–16:30

Instructions:

- This examination paper has 18 pages (including this page).
- Conditions of Examination: Closed book; No dictionary; Non-programmable calculator is allowed
- Students are not allowed to be out of the exam room during examination. Going to the restroom may result in score deduction.
- Turn off all communication devices (mobile phone, etc.) and leave them at the front of the examination room.
- Write your name, student ID, section, and seat number clearly on the front page of the exam, and on any separate sheets (if they exist).
- The examination paper is not allowed to be taken out of the examination room. A violation may result in score deduction.

Question 1 [12 marks]

The encryption algorithm of RSA is defined as:

$$C = M^e \bmod n$$

(a) What is the decryption algorithm of RSA? [1 mark]

(b) What is the public key in RSA? [1 mark]

(c) What is the private key in RSA? [1 mark]

(d) Describe the steps for generating the public/private key pair. You must state the conditions/properties of any values to be selected or calculated. (You do not need to explain why those conditions are necessary) [3 marks]

Based on the definition of RSA, there are three theoretical approaches for an attacker, knowing only public information, to discover the private information and/or a plaintext message.

(e) What public information is it assumed that an attacker knows in RSA? (Refer to the variables defined in parts (a) to (d)). [1 mark]

(f) Describe one of the three theoretical approaches that an attacker can use. [3 marks]

(g) What makes the above approach practically impossible for an attacker to use? [2 marks]

Question 2 [6 marks]

(a) User A wants to digitally sign a document M and send it to B. Give a function that describes how the signing is performed (you must also describe all variables used) and explain what is sent from A to B. [2 marks]

(b) User A wants to send a MAC authenticated message M to B. Give a function that describes how the authentication data is generated (you must also describe all variables used) and explain what is sent from A to B. [2 marks]

(c) Explain why MAC-based authentication cannot be used as a digital signature. [2 marks]

Question 3 [5 marks]

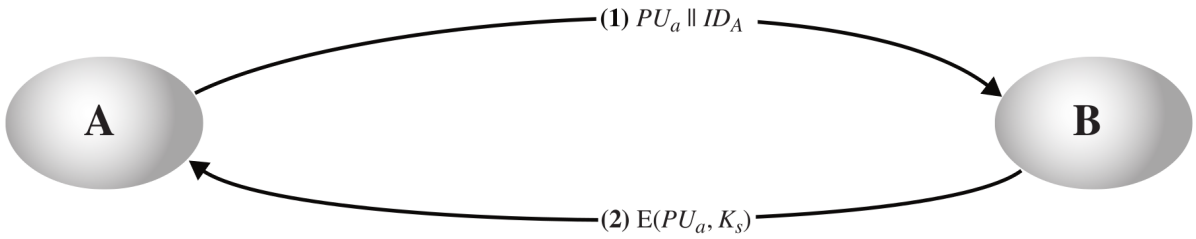

Figure 1: Protocol

Consider the protocol in Figure 1.

(a) Explain the purpose of this protocol. That is, what is the objective of performing this steps? [2 marks]

(b) Draw a diagram that shows how user C can perform a man-in-the-middle attack when this protocol is used? [3 marks]

Question 4 [7 marks]

Consider the X.509 certificate in Listing 1.

Listing 1: X.509 Certificate

```
Certificate:
    Data:
        Version: 3 (0x2)
        Serial Number: 3 (0x3)
        Signature Algorithm: sha1WithRSAEncryption
        Issuer: C=TH, ST=Pathumthani, O=TrustUs, OU=Crypto,
                CN=TrustUsCrypto/emailAddress=security@trustus.co.th
        Validity
            Not Before: Jan 25 02:25:10 2011 GMT
            Not After : Jan 25 02:25:10 2012 GMT
        Subject: C=TH, ST=Pathumthani, O=TheAuthorityCompany,
                 CN=TheAuthorityCompany/emailAddress=crypto@auth.co.th
        Subject Public Key Info:
            Public Key Algorithm: rsaEncryption
            RSA Public Key: (1024 bit)
                Modulus (1024 bit):
                    00:aa:1f:cf:01:2f:d3:2e:80:63:98:1b:0f:16:5d:
                    dd:af:e2:38:de:78:88:56:b6:14:2b:61:79:92:0b:
                    f3:7f:b6:89:7b:d0:fc:59:5a:1a:be:24:61:39:d5:
                    4d:80:3a:40:2b:7c:89:ef:5e:50:a5:3b:44:68:a9:
                    7f:97:d9:c4:9a:bf:b6:97:eb:4c:87:0d:00:96:b4:
                    f9:ea:8c:6a:cb:e0:bd:f8:a8:1f:82:d3:2b:23:3c:
                    b6:54:85:37:5b:13:1a:2e:be:0d:20:52:c5:98:b6:
                    4c:97:67:6e:b2:43:04:3f:01:41:8e:e0:2f:38:1f:
                    e1:cc:cf:0d:c2:5f:0a:d3:e1
                Exponent: 65537 (0x10001)
        X509v3 extensions:
            X509v3 Basic Constraints:
                CA:FALSE
            Netscape Comment:
                OpenSSL Generated Certificate
            X509v3 Subject Key Identifier:
                EA:1C:DC:C5:16:F2:9D:BC:61:5E:A8:D2:67:2A:06:13:C5:64:8A:AE
            X509v3 Authority Key Identifier:
                keyid:61:52:40:EA:7F:E0:EC:77:41:F6:4F:6F:7C:49:EB:05:C1:56:6D:49

    Signature Algorithm: sha1WithRSAEncryption
        a5:7a:36:91:ef:11:46:58:74:37:87:81:7a:99:ff:b6:40:4a:
        80:6a:07:69:e3:3c:33:9a:fd:31:50:e9:9f:bf:ff:36:a4:34:
        21:50:49:70:e0:88:b3:01:c9:51:26:8b:1e:8b:34:ca:4c:3c:
        a2:ab:0a:a3:b3:39:c0:fb:88:72:98:69:c9:af:42:b2:48:1b:
        4e:4a:76:e8:b4:c7:d4:f8:15:d2:5e:f8:69:fc:53:0c:ca:85:
        84:ea:e5:36:17:20:65:fc:d0:3e:d1:33:17:f7:d1:40:f8:3d:
        2a:87:f8:3c:66:8e:43:62:ea:02:ef:7a:d4:a7:55:e9:d9:2d:
        38:1a
-----BEGIN CERTIFICATE-----
MIIC5zCCAlCgAwIBAgIBAzANBgkqhkiG9w0BAQUFADCBnzELMAkGA1UEBhMCVEgx
GDASBgNVBAgTC1BhdGh1bXRoYW5pMREwDwYDVQQHEwhCYW5na2FkaTENMAsGA1UE
ChMEU0lJVDEMMAoGA1UECxMDSUNUMR4wHAYDVQQDExVDZXJ0aWZpY2F0ZSBBdXRo
b3JpdHkxKjAoBgkqhkiG9w0BCQEWG2NzczMyMi1jYUBpY3Quc2lpdC50dS5hYy50
aDAeFw0xMTAxMjUwMjI1MTBaFw0xMjAxMjUwMjI1MTBaMFYxCzAJBgNVBAYTAlRI
MRQwEgYDVQQIEwtQYXRodW10aGFuaTENMAsGA1UEChMEU0lJVDEMMAoGA1UECxMD
SUNUMRQwEgYDVQQDEwtEZW1vIFVzZXIgMjCBnzANBgkqhkiG9w0BAQEFAAOBjQAw
gYkCgYEAqh/PAS/TLoBjmBsPFl3dr+I43niIVrYUK2F5kgvzf7aJe9D8WVoaviRh
OdVNgDpAK3yJ715QpTtEaKl/l9nEmr+2l+tMhw0AlrT56oxqy+C9+KgfgtMrIzy2
VIU3WxMaLr4NIFLFmLZMl2duskMEPwFBjuAvOB/hzM8Nwl8KBKMCAwEAAaN7MHkw
CQYDVR0TBAIwADAsBglghkgBhvhCAQ0EHxYdT3BlblNTTCBHZW5lcmF0ZWQgQ2Vy
dGlmaWNhdGUwHQYDVR0OBBYEFOoc3MUW8p28YV6oOmcqBhPFZIquMB8GA1UdIwQY
MBaAFGFSQOp/4Ox3QfZPb3xJ6wXBVm1JMA0GCSqGSIb3DQEBBQUAA4GBAKV6NpHv
EUZYdDeHgXqZ/7ZASoBqB2njPDOa/TFQ6Z+//zakNCFQSXDgiLMByVEmix6LNMpM
PKKrCqOzOcD7iHKYacmvQrJIGO5Kdui0x9T4FdJe+Gn8UwzKhYTq5TYXIGX8OD7R
Mxf30UD4PSqH+DxmjkNi6gLvetSnVenZLTga
-----END CERTIFICATE-----
```

(a) Whose certificate is this? [1 mark]

(b) Whose RSA key is included in the certificate? [1 mark]

(c) What are the last two hexadecimal digits of e in the users RSA key? [1 mark]

(d) What are the last two hexadecimal digits of n in the users RSA key? [1 mark]

In general, an X.509 certificate for user A can be expressed as:

$$C_A = Data||S$$

where $Data$ is the concatenation of the fields: Version, SerialNumber, SignatureAlgorithm, Issuer, Validity, Subject, SubjectPublicKeyInfo and X509v3extensions.

(e) Write an equation for how S is calculated in the certificate in Listing 1? You must use the names of algorithms used in the above certificate (i.e. you cannot use E()), as well as clearly identify which user each key belongs to. You may use the variable $Data$ in your equation to represent the concatenation of various fields. [3 marks]

Question 5 [8 marks]

The original standard for encryption in a wireless LAN (WiFi) is called Wired Equivalent Privacy (WEP). Early devices that used WEP allowed the user to select a 10 hexadecimal digit value, which was combined with a 24-bit initialisation vector to produce the encryption key. The IV was sent as plaintext and changed for every packet sent.

(a) What is the entropy of the user selected value? [2 marks]

(b) An alternative to entering a hexadecimal value would be to allow the user to enter the key using the set of lowercase English letters as well as numbers. How many characters are needed for the key entered using letters and numbers? [2 marks]

When a user can select a string from letters and numbers they normally do not chose it randomly. One study has calculated the approximate entropy of such strings if the user can choose: any value; any value, except for those in a dictionary. The entropy values for different length strings is shown in Table 1.

Table 1: Entropy of user chosen ASCII strings

Length	*Any Value*	*Any Value, except Dict.*
6	12	20
10	19	29
14	25	34
18	31	37
20	34	39
22	36	41
24	38	43
30	44	49
40	54	59

An improved security protocol for wireless LAN is called WiFi Protected Access (WPA). It allows a 256-bit key, generated from a password chosen by the user of between 8 to 63 characters (from the set of lowercase letters and numbers). Assume a malicious user can attempt to guess the password at a rate of 1,000 guesses per second.

(c) If the user chose a 14 character password and was allowed any value, on average approximately how long would it take the malicious user to guess the password? [2 marks]

(d) If the user is allowed to choose a password with any value, except that from a dictionary, then what is the minimum password length that offers the same strength as the 10 hexadecimal digit value in part (a)? [2 marks]

Question 6 [11 marks]

In Diffie-Hellman key exchange, user Supree can calculate his public value S as:

$$S = a^{X_S} \bmod n$$

where $X_S < n$, n is a prime number, a is a primitive root of n and $a < n$. Assume Supree wants to exchange a secret, K, with user Usa.

(a) What is the equation for Usa to calculate her public value, U? [1 mark]

(b) What value does Usa send to Supree in the Diffie-Hellman exchange? [1 mark]

(c) What is the equation for Supree to calculate the secret, K_s? [2 marks]

(d) What value(s) are public in this Diffie-Hellman exchange (that is, assumed that a malicious user knows them)? [2 marks]

(e) What value(s) should only be known by Usa (that is, no other users should know them)? [2 marks]

(f) Prove that the secret calculated by Usa, K_U, is the same as the secret calculated by Supree, K_S. Show the detailed steps of your proof. [3 marks]

Question 7 [11 marks]

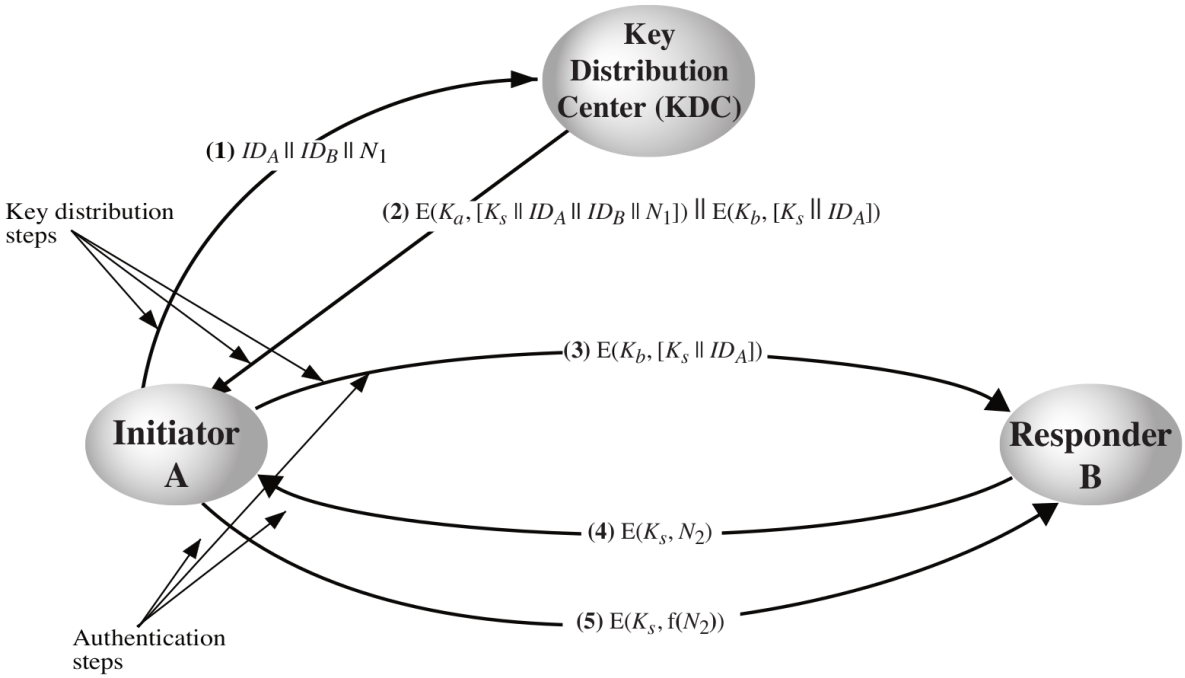

Figure 2: Key distribution protocol 1

Consider a system with 26 users (e.g. user A, user B, . . . user Z). Confidentiality of communications between users must be provided using symmetric key cryptography. Figures 2 and 3 show two alternative protocols for key distribution in the system for an example when user A wants to communicate with user B. First consider the protocol in Figure 2.

(a) What is the set of keys that is assumed to be known by each entity *before* the protocol is applied? [2 marks]

(b) What is the set of additional keys that are known by each entity *after* the protocol is applied? (that is, in addition to the keys known in part (a)) [2 marks]

(c) If an attacker intercepts all five messages during the protocol operation, list all the items that the attacker will know. [1 mark]

(d) If after the protocol operation (i.e. all five messages are sent) an attacker later replays message (3), explain how the replay attack would be detected. [2 marks]

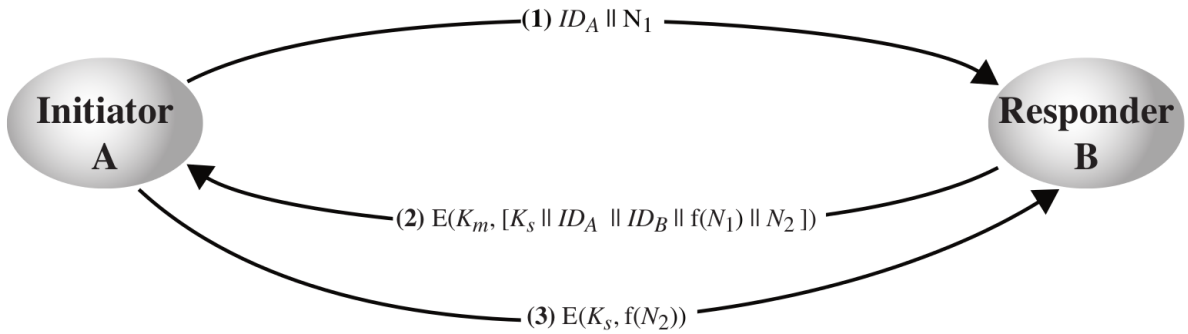

Figure 3: Key distribution protocol 2

Now compare the protocol in Figure 2 with the protocol in Figure 3.

(e) What is the total number of keys that user A is assumed to know *before* the protocol is applied in Figure 3? [2 marks]

(f) Explain an advantage of the protocol in Figure 2 compared to that in Figure 3? [1 mark]

(g) One advantage of using the protocol in Figure 3 (compared to that in Figure 2) is that it avoids performance bottlenecks at KDC. Explain another advantage of Figure 3. [1 mark]

Question 8 [12 marks]

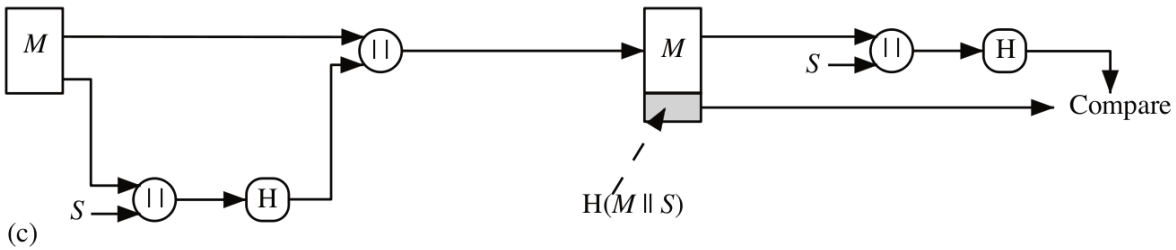

Figure 4: Security mechanism 1

Consider the mechanism illustrated in Figure 4.

(a) What is a security service that this mechanism provides? [1 mark]

(b) Explain (or define) the *one-way property* (also called *pre-image resistant property*) of a hash function. [2 marks]

(c) Explain how an attacker can defeat the above security service if the function H() did not have the one-way property. [2 marks]

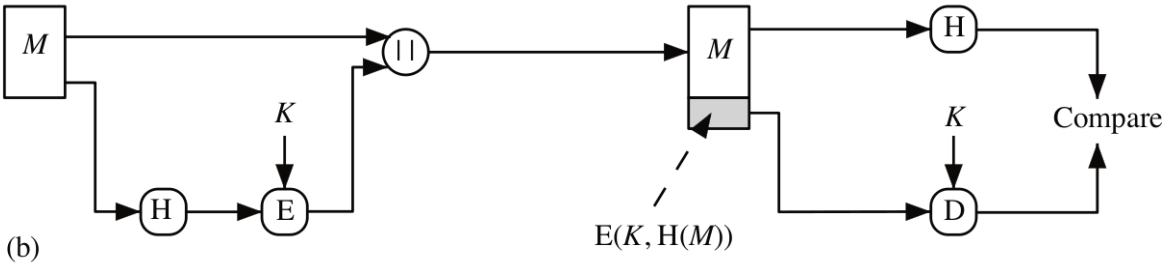

Figure 5: Security mechanism 2

Consider the mechanism illustrated in Figure 5

(d) What is a security service that this mechanism provides? [1 mark]

(e) Explain (or define) the *weak collision resistant property* (also called *second pre-image resistant property*) of a hash function. [2 marks]

(f) Explain how an attacker can defeat the above security service if the function H() did not have the weak collision resistant property. [2 marks]

(g) What is the difference between a hash function and a MAC function? [1 mark]

(h) Explain what HMAC does when used with MD5. [1 mark]

Question 9 [18 marks]

You are developing a shopping website for a company. The website allows users to register (they are given a random, 6-digit user ID and can select any password between 8 and 10 characters in length, inclusive), login to obtained personalised content and services, as well as to purchase products and services using supplied credit card information. The company runs the web server, as well as a database server for storing user and product information.

(a) What protocol(s) should be used so that information transferred between users and the web server is confidential? [1 mark]

(b) The company has obtained a digital certificate issued by the authority VeriSign. Explain how this certificate can be used for web server authentication. (Include any assumptions about the web server or browser). [2 marks]

(c) Certificates are generally not used for client (user) authentication. Explain then how client authentication is performed (including any assumptions). [2 marks]

(d) When a new user registers with the website, explain what identifying information must be stored in the database. [2 marks]

(e) Describe two methods you would implement that could prevent or deter online password guessing. For each of the methods, also describe the disadvantage of the method. [3 marks]

Consider the storage of user login information in the database. First assume that all passwords are chosen from the set of uppercase and lowercase letters. You are using MD5 128-bit, but not using a *salt* in the database. A malicious user has gained access to your database. They also have access to a rainbow table covering all passwords.

(f) Explain what information is stored in the rainbow table. [2 marks]

(g) Assuming the rainbow table allows for compressing the raw data by a factor of 1,000,000, then how big would the rainbow table be? [2 marks]

Now assume you decide to use a 20-bit *salt* value when implementing the registration/login system.

(h) Explain how the salt is chosen and what is stored in the database for each user. [2 marks]

(i) Explain the main security benefit of using a salt, and how it provides that benefit. [2 marks]